BURARI PUBLIC SCHOOL

a venture with UNIQUE

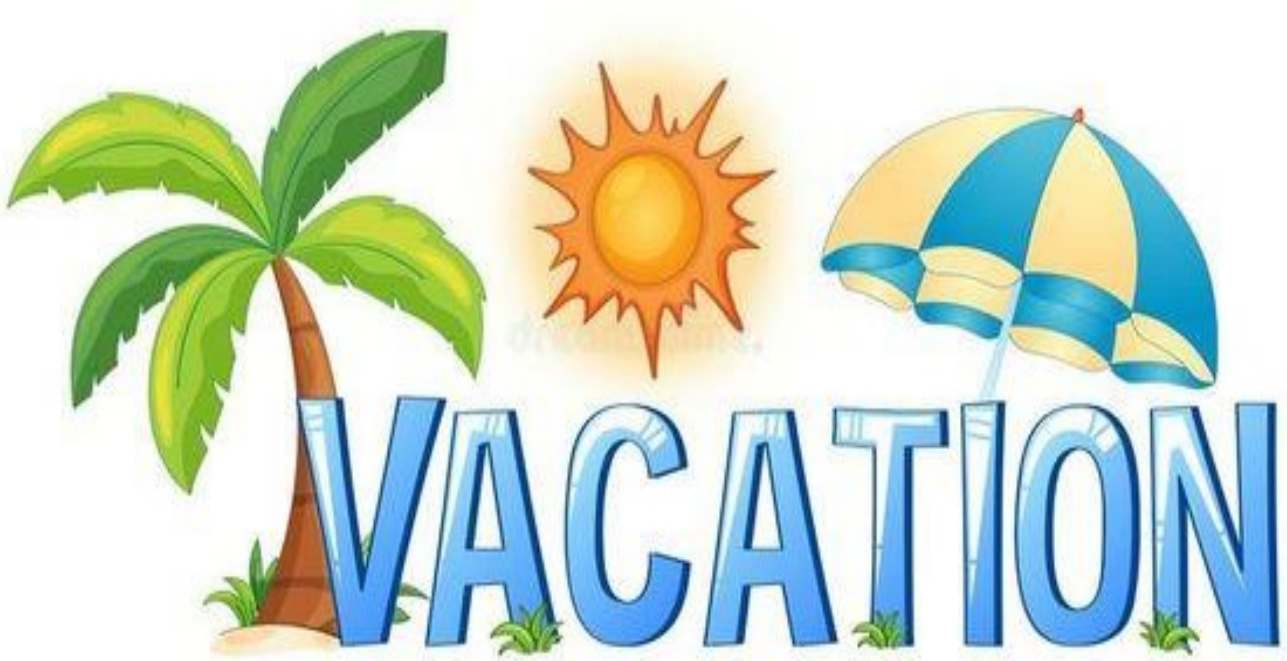

NAME:.....

CLASS:.....

ROLL NO.:.....

BURARI PUBLIC SCHOOL

a venture with UNIQUE

SUMMER HOLIDAY HOMEWORK (2024-25)

Class VI

Dear children,

- **You matter us most and we All Miss You!**
- **Stay safe**
- **Be kind to your family.**
- **Get creative**

Summer vacations are at our doorsteps. Holidays are a well-deserved opportunity to relax and rewind by indulging in activities that are pleasurable at the same educative. You are going to enjoy your holidays. It's a sincere request to all to complete holiday projects and home assignment on time. Engage yourself whole heartedly as you will learn a lot through it. Practice your hobbies or inculcate new hobbies. Do a lot of reading it can be newspapers, magazines, books or novels. Watch English news daily in order to equip yourself with the information and facts to be used as content in the writing skills.

Summer Holiday Homework is an initiative on our part, to inculcate innovativeness.
Creativity and interest in the tasks assigned to our students. It will not only enable them to recapitulate what was taught but will also help them to connect themselves to the various learning processes. Kindly ensure that your child complete the assignment neatly.

General Instructions

- All the work should be hand-written.
- Original drawings/illustrations and creative use of material will be appreciated.
- Present your work on A4 size sheet and put it in an attractive folder with your nameand class clearly written at the top.

ENGLISH

Here's a project on the bases of your English I book Lesson-4 A visit to the Pyramids (Travelogue)

1. Prepare a travel brochure of Egypt.
   IMPORTANT POINTS
   - Write a compelling headline.
   - Setting Up a Layout
   - Break up information by sections.
   - Get specific
   - Be concise and use simple language.
   - Setting Up a Layout
   - Keep your brochure content focused.
   - Double-check for important details.
   - Give readers a reason to keep your brochure.
   - Paste pictures accordingly.
   - Use colourful sheets for preparing it.

2. Prepare a list of 10 different types of phobias.
3. Design a poster to advertise local and organic foods mentioning where they come. from and why they are good for you. Draw/ paste related pictures on A-4 size sheet.
4. Collect 10 advertisements of Indian brands from newspaper/ magazine and paste on A-4 size sheets.
5. Create an album capturing moments how your mother has helped you on several occasions.
6. Complete writing skills book from page no. 13 to 22.

Note:- holiday home work do in home work note book.

WORKSHEET

A. Make questions for the answers given below.

a) Yes, I do have a pen._____.

b) I work in Patna._____.

c) My brother is better now._____.

d) This is my new pencil box._____.

e) My birthday is in June._____.

B. Identify the subject and the predicate. Circle the subject and underline the predicate.

a) At the corner of the hall stood Ramu.

b) Rose was a princess who slept for a hundred years.

c) The King offered his advice to the farmer.

d) The lion wanted to eat the rabbit.

e) He manages to reach home on time.

C. Circle the proper nouns and underline the proper nouns:

a) Mother washed Ritu's clothes in the washing machine.

b) The poem ' Ode to Autumn' was written by John Keats.

c) The capital of Nepal is Kathmandu

d) Rajiv and Priyanka are brother and sister

e) Teachers and students worked together for the exhibition.

D. Rewrite the following sentences using the right words:

a) Her (grandfather, grandmother) took out his shawl from the cupboard.

b) (Father, Mother) lost his bag in the train.

c) The (man, women) felt the loss of her dear husband.

d) The (girl, boy) saved her brother from falling down.

e) His (daughter-in-law, son-in- law) was wearing a beautiful sari.

E. Write the plural form the following:

a) goose

b) jeans

c) furniture

d) cattle

e) man- servant

f) Cactus

g) Sheep

h) Paper

i) Dozen

j) Diary

F. Use the correct plural form of nouns to fill in the blanks:

a. The news_____disheartening. (is, are)

b. The police_____chasing the thieves. (are, is)

c. The scissors_____kept in the drawer. (is, are)

d. The trousers_____washed and ironed. (is, are)

e. Wood_____generally used to make strong doors. (is, are)

f. The furniture_____kept in the adjacent room. (is, are)

g. The diagnoses_____not correct. (is, are)

h. Two t's_____added to other letters to form the word abstract. (is, are)

G. Write an essay on the topics:

a) A day in the life of a student
b) Women Empowerment
c) Corruption

H. Imagine that you meet you favorite character who could be from a cartoon, any television programme,book or movie. What would you do?
(Your favorite character – why is he/she your favorite –one day you met him or her – your reaction- you bring him or her home friend's reaction- you and your favorite character become friends- you feel special)

I. Imagine that you are a school bag. Write about a day in you life.

J. Imagine you won the first prize in a painting competition organized in your school. Write a diary entry and express Your feelings. Since you had won a prize for any of your paintings in the past, it was an exhilarating experience for you.The topic was "Make My City Green.' You may express the reaction of your friends, your class teacher, your parents.

You may also add what you had tried to depict in the painting and explain why winning the prize meant a lot to you.(Use A-4 size sheets to write question G, H, I, J)

हिन्दी

नोट - गृहकार्य स्क्रैपबुक में करना है।

- **कार्यकलाप एक**- भारत के किसी एक महान विभूति (व्यक्तित्व) के विषय में 10 वाक्य चित्र सहित लिखोI
- **कार्यकलाप दो** - अपने ग्रीष्म कालीन अवकाश के दौरान किसी एक ऐतिहासिक स्थल का वर्णन करें वह उसके इतिहास और वर्तमान स्थिति का वर्णन चित्र सहित करें।
- **कार्यकलाप तीन** - अपनी पाठ्य पुस्तक की कविताओं से सीख लेकर कोई एक 8-10 लाइन की स्वरचित कविता लिखें एंव चित्र बनाएं।
- **कार्यकलाप चार**- अपनी पाठ्य पुस्तक में प्रयोग किए गए किन्ही 20 शब्दों के विलोम, 20 शब्दों के पर्यायवाची तथा 10 मुहावरों को लिखकर वाक्य में प्रयोग करें।
- रोजाना एक पेज हिंदी का सुलेख लिखें(अलग अभ्यास पुस्तिका मे करे)।
- आप भविष्य में क्या बनना चाहेंगे और क्यों, इस विषय पर 10 वाक्य लिखिए।
- अपनी पाठ्य पुस्तक से किसी एक लेखक अथवा लेखिका के जीवन परिचय का विस्तार पूर्वक वर्णन करें व चित्र भी लगाए।

हिन्दी कार्यपत्रक

प्रश्न-1 नीचे दिए गए गद्यांश को ध्यानपूर्वक पढ़िए और पूछे गए प्रश्नों के उत्तर दीजिए ।

सच्चा मित्र एक शिक्षक की भाँति होता है। जिस प्रकार शिक्षक अपने छात्र को सन्मार्ग की ही ओर अग्रसर करता है, उसी प्रकार एक सच्चा मित्र अपने मित्र को पाप की गर्त में गिरने से बचाता है। मानव-जीवन अधिक रहस्यपूर्ण है। कभी-कभी जीवन में ऐसे अवसर उपस्थित हो जाते हैं, जब मनुष्य की धर्म-बुद्धि नष्ट हो जाती है और उसका मन तेज़ गति से पाप की ओर दौड़ता है। ऐसे समय में मित्र का ही उपदेश अधिक कल्याणकारी सिद्ध होता है। मित्र के उपदेश का जितना प्रभाव हृदय पर पड़ता है, उतना और किसी का नहीं।

निर्देश : **- प्रश्नो के उत्तर सुलेख वाली अभ्यास पुस्तिका मे लिखे**

(i) उपर्युक्त गद्यांश का सार लगभग एक-तिहाई शब्दों में लिखिए।

(ii) सच्चे मित्र और शिक्षक में क्या समानता है?

(iii) मनुष्य पाप की ओर क्यों प्रवृत्त हो जाता है?

(iv) उपर्युक्त का शीर्षक बताओ।

प्रश्न-2 किसी भी विषय पर एक औपचारिक तथा एक अनौपचारिक पत्र लिखिए (सुलेख वाली अभ्यास पुस्तिका मे लिखे) ।

प्रश्न-3 दिए गए उपसर्ग से शब्द बनाइए।

1.	अ -	**2.**	आ -
3.	उप -	**4.**	प्र -
5.	कु -	**6.**	नि -
7.	उत् -	**8.**	परा -
9.	अनु -	**10.**	सम् -

प्रश्न-4 निम्नलिखित शब्दों की संधि-विच्छेद कर भेद का नाम लिखो -

क) कपींद्र =	ख) महोजस्वी =
ग) अन्वय =	घ) दशानन =
ङ) महेंद्र =	च) भवन =
छ) वनौषधि =	ज) तीक्षात =
झ) वधूत्सव =	ज) नायिका =
झ) राजर्षि =	ञ) मात्राज्ञा =

प्रश्न 5 . सही विकल्प चुनिए ।

1. अति **+** आवश्यक का योग होगा**.....**

(i)अत्यावश्यक **[ ]** **(ii)**अत्येव्श्यक **[ ]** (**iii**)अतिवाश्यक **[ ]**

2. साभार शब्द से उपसर्ग और प्रत्यय अलग करो।

(i) सा+भार] (ii)स+ आभार [ ] (iii)साभ + आर [ ]

3. दुकानदार शब्द में प्रत्यय है।

(i) आर [ ] (ii) दूकान [ ] (iii) दार [ ]

4. अनपढ़ शब्द में उपसर्ग है।

(i) अन [ ] (ii)अ [ ] (iii)कोई नहीं [ ] (iv)सभी [ ]

5. **<u>आदर</u>** शब्द में उपसर्ग शब्द हैं

(i) आ [ ] (ii) दार [ ] (iii) आद [ ]

6. शब्द के अंत में लगकर अर्थ बदलने वाले शब्दांश को**.....** कहते-

(i)प्रत्यय [ ] (ii)उपसर्ग [ ] (iii)समानार्थी [ ]

प्रश्न 6 . दिये गए शब्दो की संधिविच्छेद कीजिए -

नरेंद्र = नर + इंद्र

सुरेंद्र = _____

सत्येंद्र = _____

परीक्षा= _____

दिशांतर= _____

महानंद= _____

रविंद्र= _____

गिरीश= _____

रेखांश= _____

अतीव= _____

सत्येंद्र= _____

कविश= _____

हरीश= _____

रजनीश= _____

देवालय= _____

देवेंद्र= _____

रमेश= _____

सुरेश = सुर + ईश

महेश= _____

महोदय= _____

इत्यादि= _____

देवर्षि= _____

स्वागत= _____

सदैव= _____

महोत्सव= _____

राजेंद्र= _____

परोपकार= _____

उमेश= _____

प्रत्येक= _____

स्वार्थी = _____

धर्मार्थी= _____

जानकीश= _____

सूर्योदय= _____

राकेश= _____

MATHEMATICS

Do the MATHS HHW in separate notebook.

- Learn and write tables 2 to 25.
- Learn and write squares of 1 to 30.
- Learn and write cubes of 1 to 10.
- Do practice of ch-1, ch-2 and ch-5.

Project work:

1. Prepare a chart of all formula of mensuration (perimeter and area of 2D shapes with figures) on A3 size sheet. **(Roll no. - 1 to 10)**.
2. Prepare a chart on Classification of Triangles (On the basis of side and on the basis of angle). **(Roll no. - 11 to 20).**
3. Prepare a 3-D model on types of Quadrilaterals with their properties. **(Roll no. - 21 to 28)**.

WORKSHEET

Do the MATHS HHW in separate notebook.

Q.1. Find the LCM of the following:

1) 16, 24 and 40
2) 72, 96 and 120

Q.2. Simplify using the BODMAS rule:

1) 15 ÷ [3 - 4 - {6÷3 - (2 + 6)}]
2) (15) + 4 - [8 +9 - {2 + 18 ÷ (2 -1)}]
3) 5 + [7 - 6 - 8 - 9 - 3 + (4 + 5)}]
4) 15 - {3 + (5 - 7) + 6(0 + 5)}

Q.3. Arrange the following fractions in ascending order:

1) 2/3, 1/10, 2/5, 4/3, 2/6.
2) 7/8, 1/8, 4/8, 3/8, 9/8.

Q.4. Arrange the following fractions in descending order:

1) 5/3, 7/8, 9/4, 3/2.
2) 3/8, 5/6, 3/4, 5/12.

Q.5. write five equivalent fractions of the following:

1) 2/5 3) 12/17
2) 8/11 4) 9/13

Q.6. Add the following fractions:

1) 8/5 and 4/3 2) 9/5 and 11/12

Q.7. Find the HCF of the following:

1) 84 and 144 2) 120 and 168

Q.8. A shoe factory manufactured 66250 shoes in 250 days. How many shoes did it manufacture per day?

Q.9. The LCM of two numbers is 60. If the product of the two numbers is 180, find their HCF.

Q.10. The cost of a dozen oranges is ₹144. Find the cost of 19 oranges.

Q.11. The perimeter of a rectangle sheet is 200 cm. If the length is 60 cm, find its breath and area.

Q.12. Find the circumference of a circle whose diameter is 14 cm.

Q.13. The product of two numbers is 270. One of the numbers is 15. Find the other number.

Q.14. The sides of a triangle are 23 cm, 42 cm, and 35 cm. Find its perimeter.

Q.15. ABC is a triangle, right angled at C. If AB = 13 cm and AC = 5 cm, find BC (Using Pythagoras theorem).

Q.16. Write all the prime and composite numbers from 1 to 100.

Q.17. A ribbon of length 21/5 m is cut into small pieces of length ¾ m. Find the number of pieces of ribbon.

SCIENCE

- **Activity:**
- Make a chart of sources and functions of some vitamins (given on page no. 5, Ch-1) and Diseases caused by deficiency of vitamins and minerals (given on page no. 9, Ch-1). (Do it on A-3 size sheets).

- 'Adulteration' is the process of adding undesirable and harmful impurities in a substance. Many items sold in the market are adulterated. Make a list of four such items and the possible impurities present in them. Also state the method of separation you can use to separate the impurities. Make the following columns:
- S.No. | Item | Impurity or adulterant | Method of separation
- (Do it on A-4 Size coloured sheets).

- Make a chart on A-3 size sheet writing the difference between plants and animals based on their characteristics like nutrition, locomotion, growth, reproduction, excretion and respiration. (Take help from your Science course book page no. 52, Ch-4).
- Prepare 20 MCQ's from chapter 3 'Materials of Daily Use'.
- Read Ch-4 'Living and Non-Living Things' and write 20 difficult words in your Science notebook.

Project:

- Follow the standards of CBSE while making your project work.
- Your best activity out of the three will be considered as your project work.
- (Your Project should contain detailed information about the topic and related model/pictures should be there.)

WORKSHEET

All living things need energy to do work and for growth and repair. They get this energy from the food. Our body uses this energy for doing work. We eat different varieties of food like rice, bread, vegetables, eggs, butter, sweets, cheese, etc. Materials needed to prepare any food item are called **ingredients**. Two or more than two ingredients are needed to prepare a **dish**.
Example: To prepare boiled rice, rice and water are used, so rice and water are the ingredients for boiled rice. Plants are a source of a wide variety of nutrients required to keep the human body in perfect working condition. Humans consume everything from fruits, flowers, even the stem of some plants, leaves and stem-like lettuce, celery, roots of some plants like carrots, beetroot, and seeds like wheat, rice, etc. We get milk, eggs, meat, honey, fish, etc. from animals.

Plants make their food themselves by the process of photosynthesis so they are called

autotrophs. Animals, including humans; do not make their food. They eat foods prepared by plants are called **heterotrophs**. Heterotrophs are divided into following types on the basis of their food habit.

Herbivores: Animals which eat only grass and plant products are called herbivores. Cow, Elephant, Camel, Deer, Goat, etc. are examples of Herbivores.

Carnivores: Animals which eat flesh of other animals are called carnivores. Lion, jackal, frog, tiger, lizard, snake, etc. are examples of Carnivores.

Omnivores: Animals which eat both plants and meat are called omnivores. Crow, monkey, bear, human, sparrow, etc. are examples of Omnivores.

Q.1. Name five plants and their parts that we eat.

Q.2. Fill in the blanks with the words given:

(Herbivore, plant, milk, sugarcane, carnivore)

(a) Tiger is a _____because it eats only meat.

(b) Deer eats only plant products and so, is called _____.

(c) Parrot eats only _____products.

(d) The _____that we drink, which comes from cows, buffaloes and goats is an animal product.

Q.3. What are the ways we can think of to avoid wastage of food?

Q.4. Mark the most appropriate option:

A. The process of conversion of water into its vapour is called _____.

a) Precipitation

b) Condensation

c) Evaporation

d) Sublimation

B. Which of the following is the basis of separation for filtration?

a) Difference in size of the particles.

b) Difference in mass of the particles.

c) Difference in weight of the particles.

d) Difference in density of the particles.

C. Which of the following factors would be used in winnowing to separate heavier and lighter components of a mixture?

a) Water

b) Wind

c) Air

d) Seawater

D. Name the method that can be used for separating the following:

a) Water and black gold

b) Chana and salt

c) Green chillies from poha

E. Which of the following techniques is used to separate two immiscible liquids?

a) Decantation

b) Filtration

c) Sedimentation

d) All of the above

Q.5. Fill in the blanks

a) Machines are used to thresh large quantities of _____.

b) _____are dried in the sun before they get separated from the grain.

c) The substances to be separated may be particles of different _____or _____.

d) When steam comes into contact with an ice-cooled metal plate, it _____and turns into liquid water.

e) A solution is said to be _____if it cannot dissolve more of the substance in it.

SOCIAL STUDIES

Q 1. People in different regions of India have different lifestyles. Isn't it Interesting that the dressing habits, eating habits, festivals, etc., are remarkably different, yet they live in harmony? How does India depict unity in its diversity?
(Use A - 3 size sheet)

Q 2. Visit a mall and a local market area, compare both and write a report based on the information collected. Your report may include the following:
- Kind of buyers and sellers in both places.
- The crowd that is found at these places.
- The working environment and availability of various products.

(Use A - 3 Size Sheet)

Q 3. PROJECT
Prepare a Project based on the topic MAPS
Introduction
What is a Map?
How many types of Maps are there?
Explain the components of Maps:
- Distance
- Symbols
- Title/Heading of the Map

What are Directions?
What is Legend or Key?
What is Sketch?
What is Plan?
What is an Atlas?
Conclusion
(Use A - 4 Size, One Side Ruled White Sheets)

Q 4. Collect more information about the life and contribution of some of the great scientists and mathematicians of Ancient India and write this information in a Scrap File. (Cover and Decorate the File).

Q 5. People in the earlier days used to eat natural foods only as compared to modern times when junk food is usually eaten. Write a few lines about why we should develop a habit of eating natural foods and avoid eating junk foods.
(Use A - 3 Size Colored Sheet)

WORKSHEET

SECTION - A

Ques 1. Choose the correct options:

(i) Which state produces Pashmina wool
(a) Delhi (b) Kolkata (c) Ladakh

(ii) What is the shape of the earth?
(a) sphere (b) cube (c) geoid

(iii) Arthashastra was written by

(a) Ashoka (b)Akbar (c) Chankya

(iv) What are celestial bodies?
(a) sun (b) moon (c) both

Ques 2. Fill in the blanks:

(a) The pole star indicate the_____direction.

(b) _____reached Central India through Ladakh.

(c) The major product grown in Kerala are_____.

(d) _____are not religious in nature.

SECTION – B

Ques 3. Answer the following question in one word.

a) In which city of India is Jallianwala Bagh situated?
b) What is the name given to full moon night?
c) Thousands of years ago people lived along the banks of which river?
d) What is the name given to new moon night?

Ques 4. Give two examples of each.

a) Names of India
b) Gas giants
c) Two freedom fighters
d) Places where wheat and barley were grown
e) Official languages of India

SECTION-C

Ques 5. Answer the following questions in one or two sentences:

(a) What is prehistory?

(b) How id India a diverse country?

(c) Why is earth called Blue planet?

Ques 6. Answer the following questions in briefly:

(a) Write two differences between Kerela and Ladakh.

(b) Write a short note on the biggest member of the solar system.

(c) Two difference between archaeological and literary sources.

Ques 7. Answer the following question in detail:

(a) State four features of stars.

(b) Give ten examples of monuments in India.

(c) Why are Pashmina shawls expensive?

SECTION-D

Ques 8. Think and answer.

a) What is the importance of literature in modern society?
b) What do you mean Unity in Diversity?
c) Why should you not look at a solar eclipse with your naked eyes?

Ques 9. Create a mind map on historical sources.

Note:- Social study + general Knowledge holiday home work do in a separate note book.

संस्कृत

1. संस्कृत वर्णमाला के व्यंजनों को चित्रों के साथ प्रस्तुत करे (जैसे- छ = छत्रम् ☂)
2. एक चार्ट पेपर पर फलों के चित्र बनाकर उनका नाम संस्कृत में लिखें।
3. 1 से 20 तक की गिनती संस्कृत में लिखे तथा चित्र भी बनाएं (जैसे त्रयः ✿✿✿)
4. एकवचन द्विवचन एवं बहुवचन के पाँच उदाहरण लिखिए तथा चित्र भी बनाए।
5. संस्कृत की प्राचीनता एवं उसके महत्व को बताते हुए 10 पंक्तिया लिखिए।

(यह सारा कार्य आपको एक स्क्रैपबुक पर करना है।)

संस्कृत कार्यपत्रकम

1. **.वर्णसंयोगं कुरुत। वर्ण-संयोग कीजिए।**
   - उ + प् + अ + व् + अ + न् + अ + म् =
   - न् + य् + आ + य् + अ =
   - व् + इ + श् + र् + आ + म् + अ =
   - न् + इ + ध् + इ =
   - न+ अ + म + अ + क् + अ =
   - श + र + ई+ म + आ +न +अ =
   - न् + औ + क + अ + र +अ =
   - क्+ ष् +अ+ त् +र्+ इ +र् +अ =
2. **शब्दो के अर्थ लिखिए ।**
   - उपवनम् =
   - ताम्रम् =
3. **संस्कृत में फलों के नाम लिखिए।**
   - नाशपाती =
   - केला =
   - अमरूद =
   - आम =
   - मौसमी =
   - अनार =
   - चीकू =
   - तरबूज =
   - पपीता =

- सेब =
- संतरा =

4. **दिए गए हिंदी के अंकों को संस्कृत में लिखिए।**

- दस =
- बारह =
- तेरह =
- बीस =
- सत्रह =
- दो =
- ग्यारह =
- सोलह =
- तीन =

5. **संस्कृत में सब्जियों के नाम लिखिए।**

- लहसुन =
- अदरक =
- लौकी =
- तोरी =
- टमाटर =
- प्याज =
- गोभी =
- पालक =
- लहसून =
- पत्तागोभी =
- सीता फल =

6. **दिए गए शब्दों का वर्ण विच्छेद कीजिए।**

- कक्षा =
- ज्ञानी =
- विधायक =
- क्षमा =
- कमाल =
- लापता =
- विद्यालय =
- सरोज =
- नमस्ते =
- काल =
- दुर्गा =
- स्वादिष्ट =

7. **दिए हुए वर्गों के वर्ण लिखिए।**

- क वर्ग =
- च वर्ग =
- ट वर्ग **=**
- त वर्ग **=**
- प वर्ग **=**

General Knowledge:

Q.1 Collect the top news headlines (pictures also) from the newspaper for 20 days and paste them in your scrapbook. For each day, the headlines to be collected are:

a. Two National News
b. Two International News
c. One Discovery or Invention
d. One Sports News

Q 2. Learn and write the name of states and their capitals, of India. Label and locate the same on the political map of India.(to be done in the same scrapbook, used for question no.1)

Q 3. On an outline Physical map of India mark and label the following:

A) Mountains: Himalayan Mountain, Vindhyas, Saputra
B) Rivers: Ganga, Narmada, Tapi, Brahmaputra, Indus and Mahanadi (to be done in the same scrapbook, used for question no.1)

Q 4. Choose any 5 states of India and mention the following about them:

a) Festivals
b) Food
c) Dress
d) Temple
e) religion
f) language(to be done in the same scrapbook, used for question no.1)

Q 5. Paste the pictures of Indian Nobel Prize Winners in the same Scrap File.

Note:- Social study + general Knowledge holiday home work do in a separate note book

WORKSHEET

Ques 1. Make a list of 12 major dams in India and write the names of the rivers across which they are built.

Ques 2. Who is known as the mother of Indian Revolution? Write about 15 lines on her.

Ques 3. Find out who is a trained Bharatnatyam dancer and landed her first lead role in 1986 in the Hindi Bollywood film. Write ten lines on her.

Ques 4. Find out iconic landmarks of your state that you have visited and also paste their pictures.

Ques 5. Make a list of 10 current affairs of the month of June.

Ques 6. Write a debate on your favorite topic having, 10 dialogues from each side.

Ques 7. Draw a beautiful Indian National Flag on A-3 size sheet.

Ques 8. Write the states & their capitals of India and Union Territories.

Note:- Social study + general Knowledge holiday home work do in a separate note book

COMPUTER

- Make a chart on the topic "Building Blocks of a Computer".

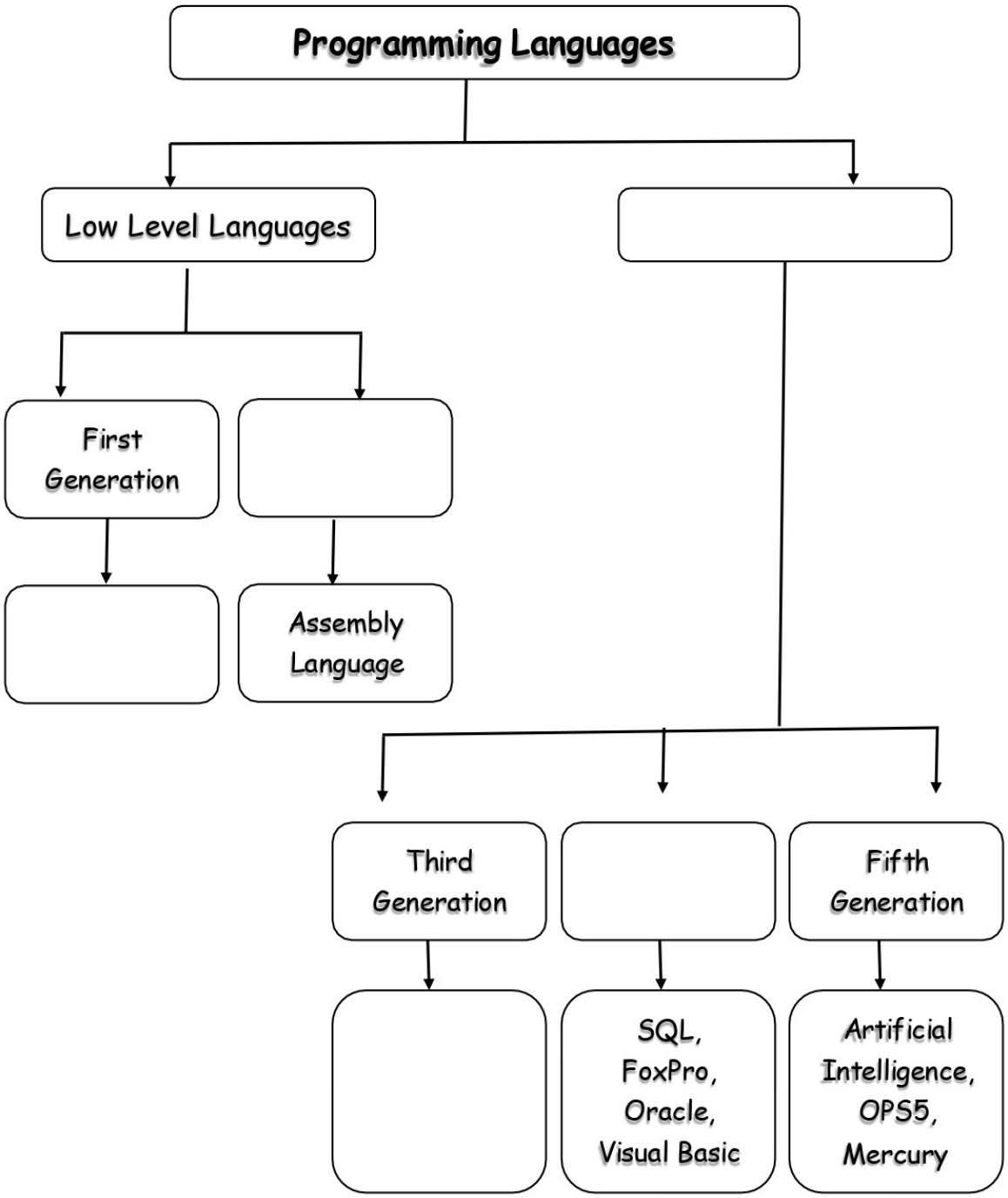

- **Complete the chart by writing the languages and their generation**

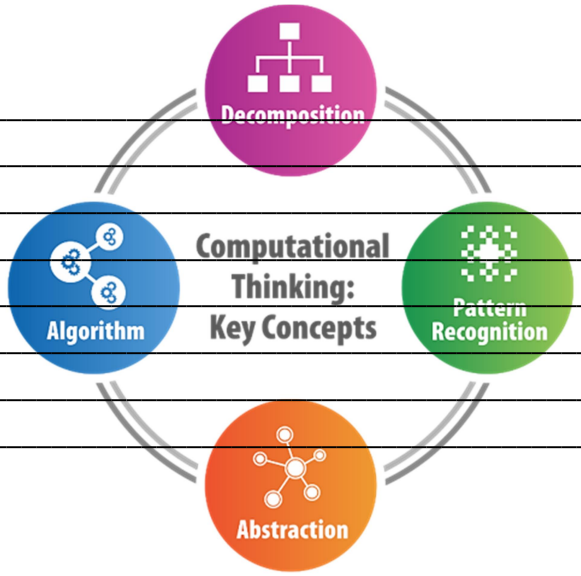

Q. What is computational thinking?

Q. Paste a picture of Artificial Intelligence & write about it.

Introduction

Which is the icon of PowerPoint?

A. 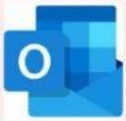
B. 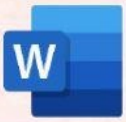
C. 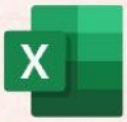
D. 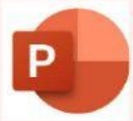
E. 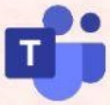

What can PowerPoint help us to create?

A. Documents
B. Worksheets
C. Presentations
D. Drawings

Which elements are multimedia? (Choose 5 options)

A. Image
B. Video
C. Food
D. Book
E. Animation
F. Audio
G. Text
H. Flavor

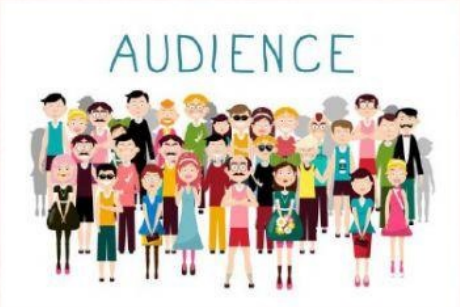

Why should we use multimedia in our presentation? (Choose more than 3 options)

A. More interesting
B. To help audience remember our presentation easily
C. More boring
D. More attractive
E. To make audience sleepy
F. To help audience understand our presentation easily

What should we do FIRST to create a well-structured multimedia presentation?

A. Search for pictures and videos
B. Type text
C. Plan
D. Choose a design

TYPES OF SOFTWARE

Please read the instructions carefully and answer all questions in the space provided.

What is an Operating Software?

What is an Application Software?

Look at the pictures below. Write the word 'Application' if you believe that the picture is an Application Software icon or write 'Operating' if you believe that the picture is an Operating Software icon.

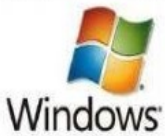

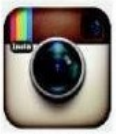

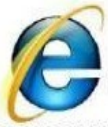

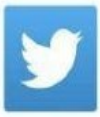

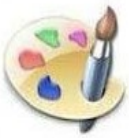

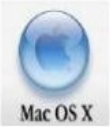

Fill the boxes to complete the memory chart.

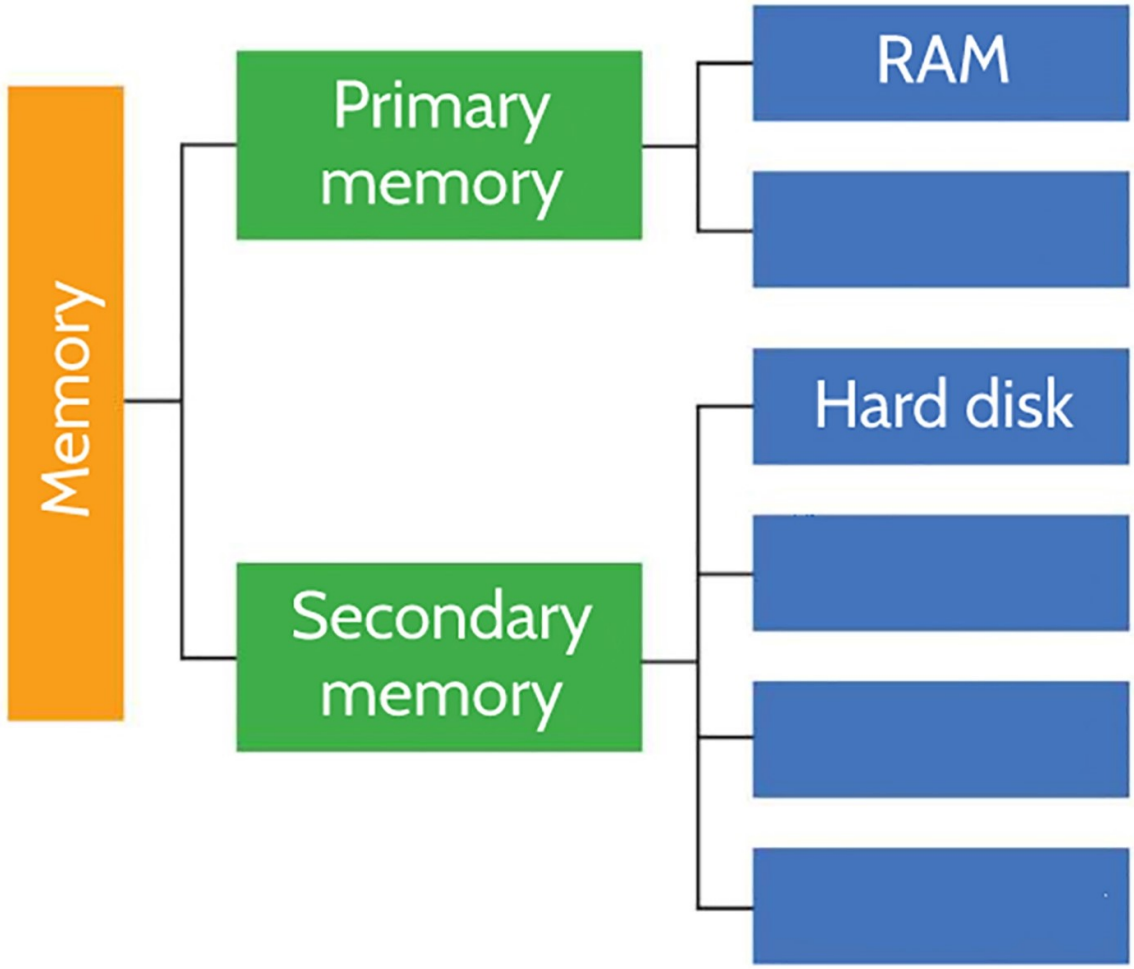

- **Write the name of the views of Ms-PowerPoint window:**

1. 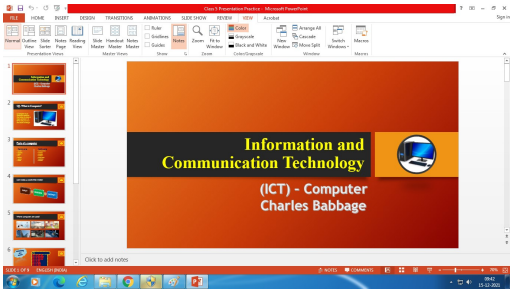

2. 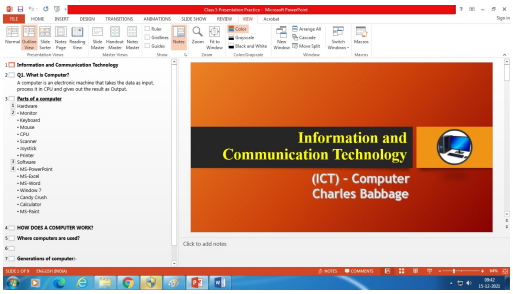

3. 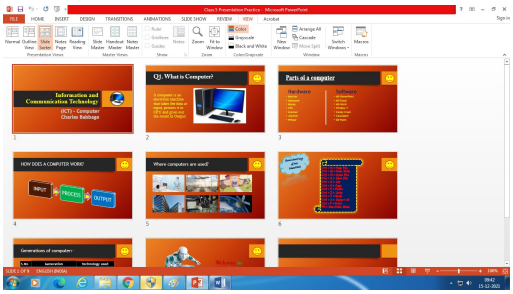

4. 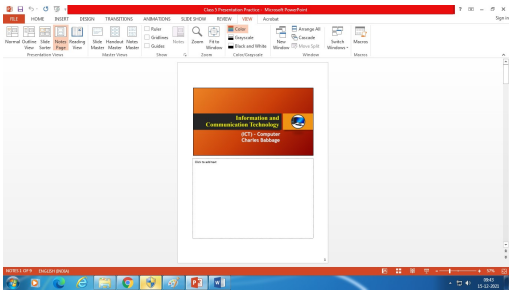

5. 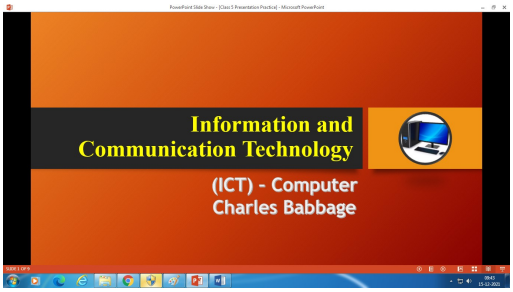

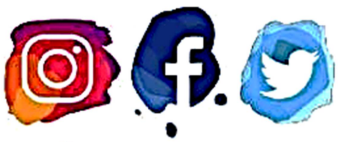

Q. Identify and write the correct words for the following:

a. social networking sites	b. download	c. log in/on	d. reply
e. search engine	f. password	g. comment	h. delete
i. log out/off	j. upload	k. account	l. internet connection

1. _____.

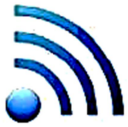

2. _____.

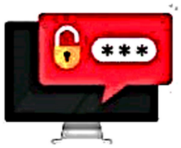

3. _____.

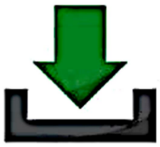

4. _____.

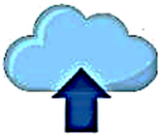

5. _____.

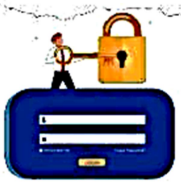

6. _____.

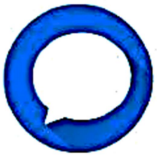

7. _____.

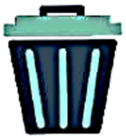

8. _____.

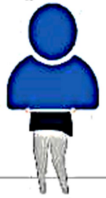

9. _____.

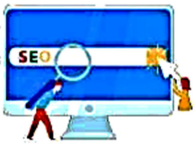

10. _____.

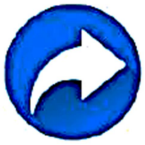

11. _____.

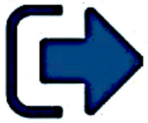

12. _____.

Moral Minds

1. Share your understanding of the following values with your friends and family. Write below how you will cultivate these values in yourself.

(i) Gentleness.

(ii) Harshness.

(iii) Humility.

(iv) Forgiveness.

2. How can we remain positive even after facing an unpleasant experience?

3. Make a poster on the things that give you joy and happiness.

4. Think and write about the importance of humility in your life.

5. Write a note on positive thinking.

Do the HHW in home work note book.

French

Prepare a scrap book and paste pictures based on the culture of France. (monuments, museums, landmarks, cheese, wines, republic day, landmarks, flag, food, fashion, etc)

Drawing

1. Origami (crab) page no. 68 (On A3 size sheet)
2. Craft (gift box) page no. 69
3. Craft (Funky box) page no. 70
4. Make Paper Mache bowl